Name _____

Practice
1-5

Counting on the Number Line

Write the missing numbers for each number line.

1.

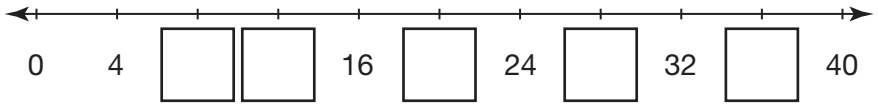

2.

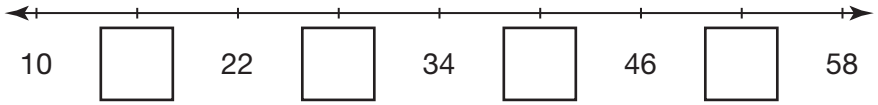

3.

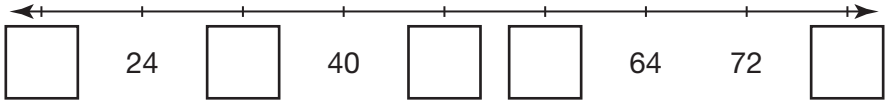

Write the number that points *J* and *K* represent on each number line.

4.

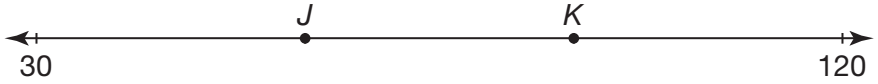

_____

5.

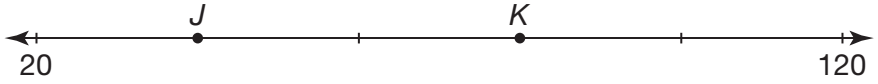

_____

6. **Communicate** How can you find what each mark represents on a number line?

_____

_____

7.

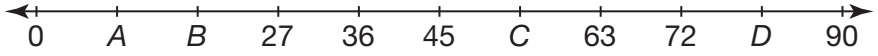

Which point on the number line represents 18?

A *A* **B** *B* **C** *C* **D** *D*

Copyright © Pearson Education, Inc., or its affiliates. All Rights Reserved.