Name _____

Practice
11-2

Angles

Tell if each angle is right, acute, or obtuse.

1.

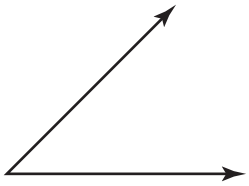

_____

2.

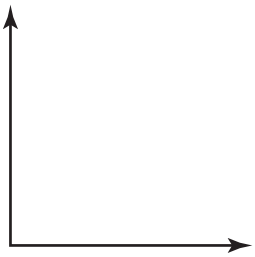

_____

3.

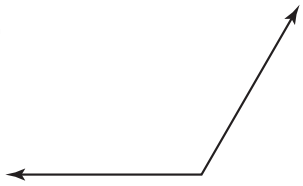

_____

4.

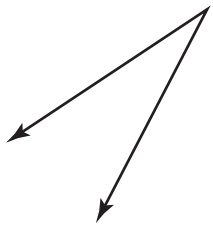

_____

Draw a picture of each.

5. Acute angle

6. Ray

7. Right angle

8. Obtuse angle

9. How are perpendicular lines and intersecting lines alike? How are they different?

_____

_____

10. **Reasoning** Jill said that an angle is made of any two rays. Is she correct? Explain.

_____

_____

11. At what time do the hands of a clock form an acute angle?

A 2:00 **B** 4:00 **C** 6:00 **D** 8:00

Copyright © Pearson Education, Inc., or its affiliates. All Rights Reserved.