Unit 7 Review

I can **find** the volume of a cube model.

1.

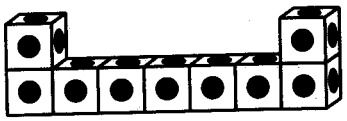

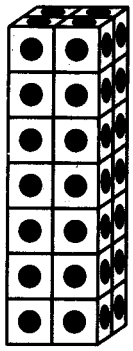

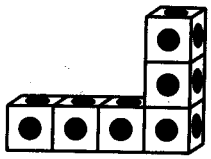

Please find the volume of each of the following cube models.

I can **draw** the plans for a cube structure.

2.

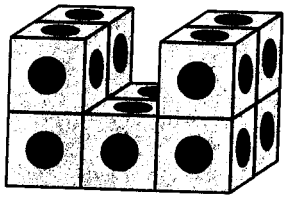

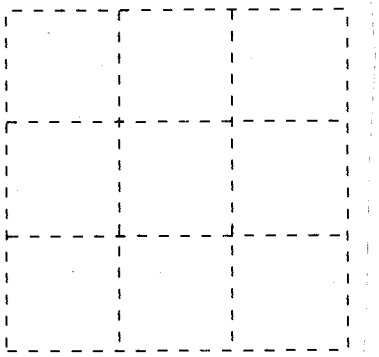

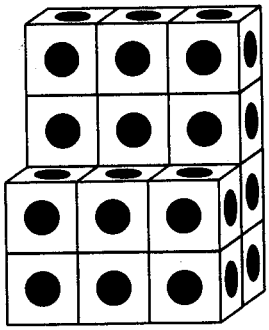

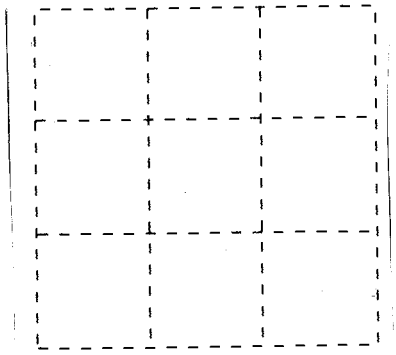

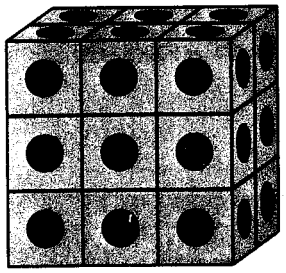

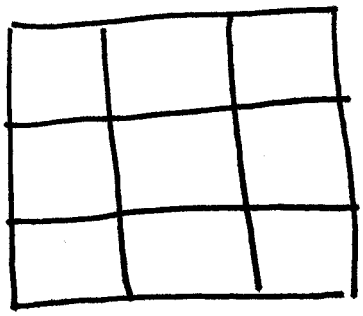