Name _____

Practice
9-3

Fractions and Sets

In **1** through **3**, write the fraction of the counters that are shaded.

1. 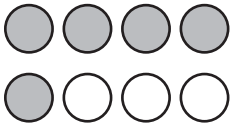

_____

2. 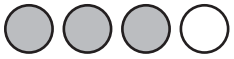

_____

3. 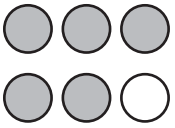

_____

Draw a picture of the set described.

4. 4 shapes, $\frac{3}{4}$ of the shapes are squares

5. 6 shapes, $\frac{1}{6}$ of the shapes are circles

6. 8 shapes, $\frac{7}{8}$ of the shapes are triangles

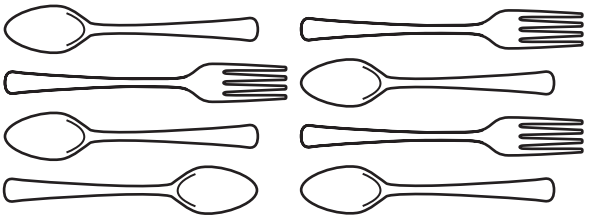

In **7** and **8**, use the utensils to answer the questions.

7. What fraction of the utensils are forks?

_____

8. What fraction of the utensils are spoons?

_____

9. **Persevere** Johnny bought 6 movie tickets and spent $54. Of the tickets he bought, $\frac{3}{6}$ were children's tickets that cost $8 each. The other tickets were adult tickets. How much does one adult ticket cost?

_____

10. Pamela has 4 pink ribbons, 3 green ribbons, and 1 blue ribbon. What fraction of Pamela's ribbons are green?

A $\frac{1}{3}$ **B** $\frac{3}{8}$ **C** $\frac{2}{3}$ **D** $\frac{3}{4}$

Copyright © Pearson Education, Inc., or its affiliates. All Rights Reserved.