Name _____

Practice
15-1

Polygons

Name each polygon. Then tell if it appears to be a regular polygon.

1.

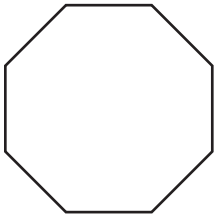

_____

_____

2.

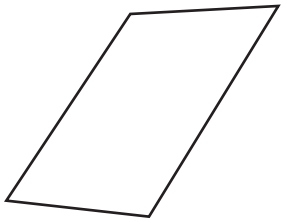

_____

_____

3.

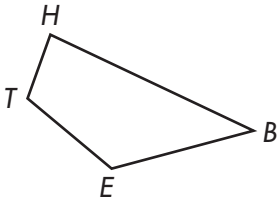

Name the polygon. Name the vertices.

_____

_____

4. Which polygon has eight sides?

A quadrilateral **B** pentagon **C** hexagon **D** octagon

5. **Writing to Explain** Draw two regular polygons and two that are irregular. Use geometric terms to describe one characteristic of each type.

_____

_____

_____

Copyright © Pearson Education, Inc., or its affiliates. All Rights Reserved.